A.

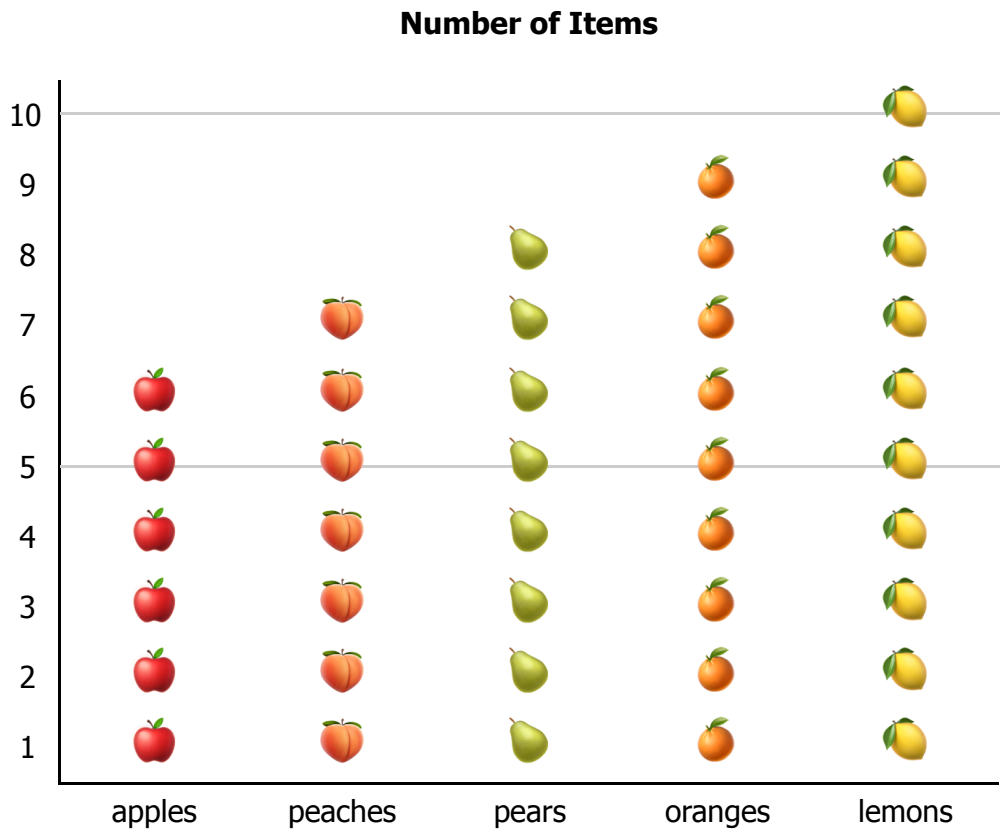

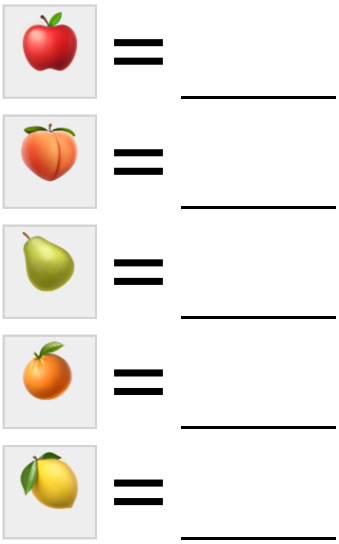

Number of Items
10
9
8
7
6
5
4
3
2
1
apples
peaches
pears
oranges
lemons

=
=
=
=
=

A.

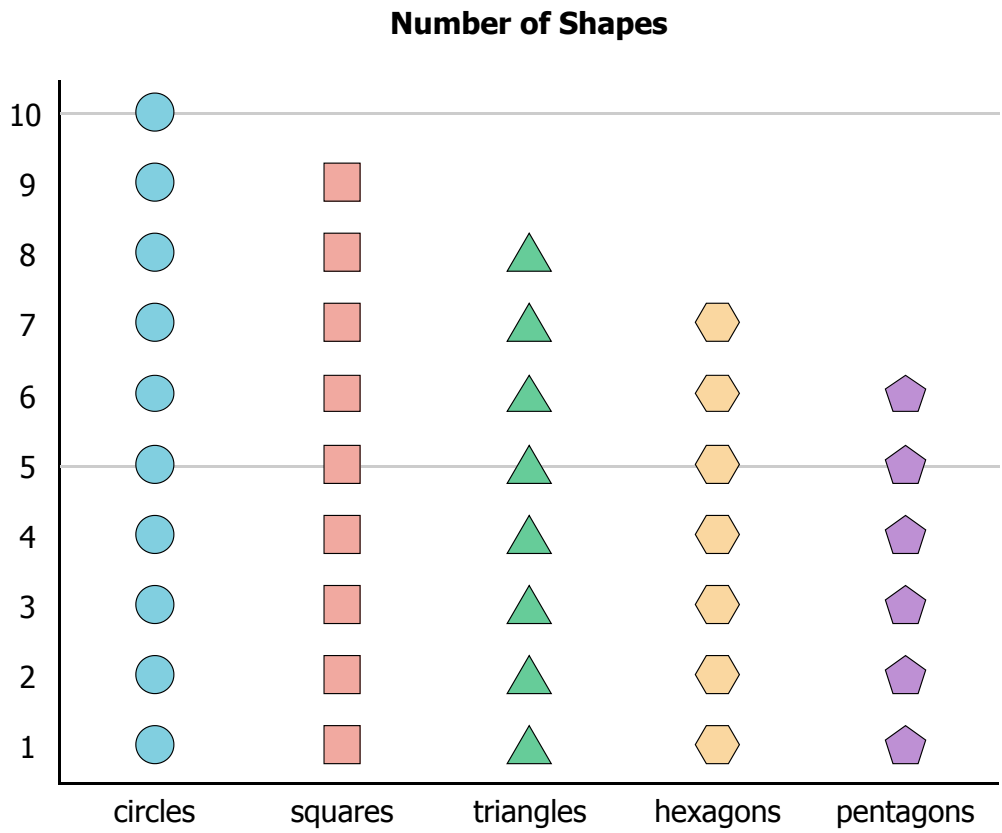

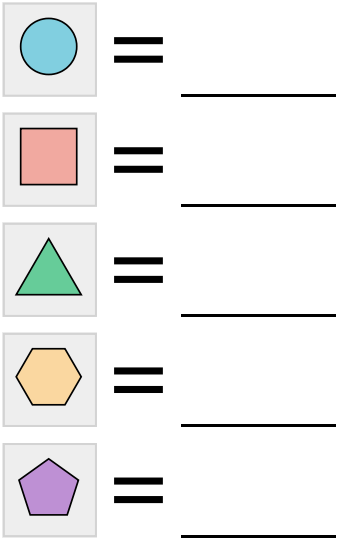

Number of Shapes
10
9
8
7
6
5
4
3
2
1
circles
squares
triangles
hexagons
pentagons

=
=
=
=
=

A.

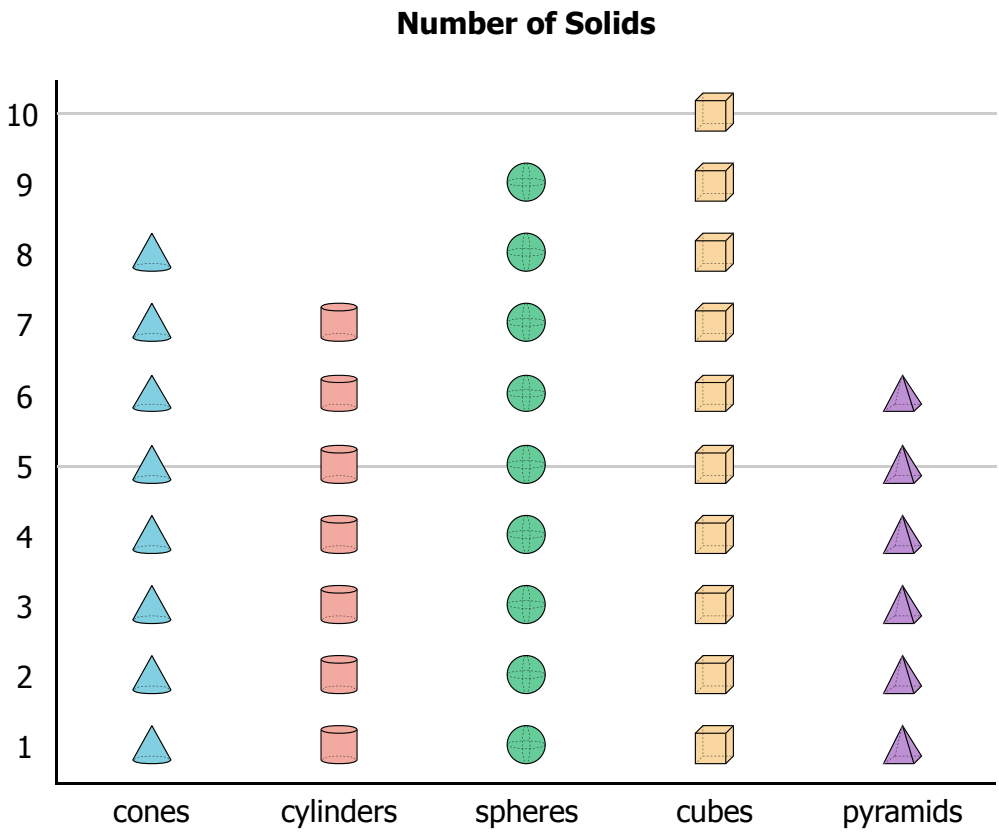

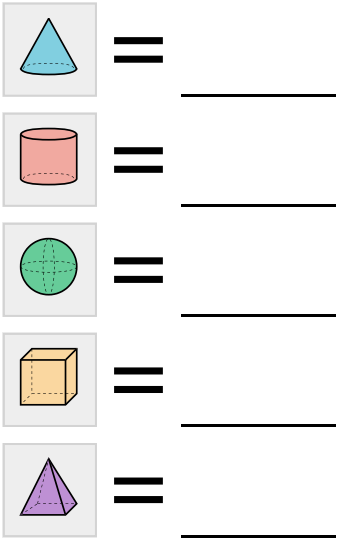

Number of Solids
10
9
8
7
6
5
4
3
2
1
cones
cylinders
spheres
cubes
pyramids

=
=
=
=
=

Name: Problem of the Day Lesson 64

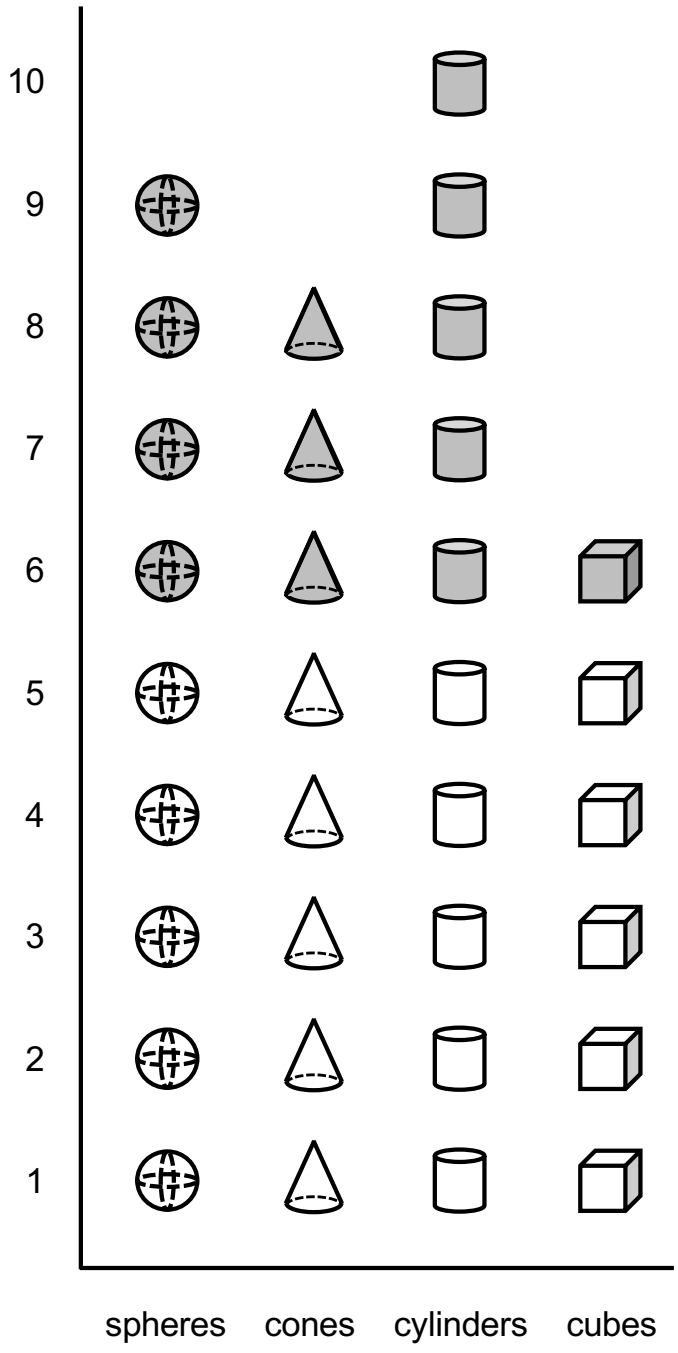

Count and compare the number of solid shapes.

a. How many spheres?

6 7 8 9 10

b. How many cones?

6 7 8 9 10

c. How many cylinders?

6 7 8 9 10

d. How many cubes?

6 7 8 9 10

Name:

GRAPHS TO 10 - B

Color the trucks. Then figure out how many and write the total at the top.

6				
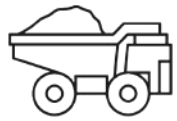	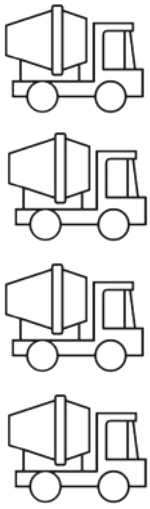	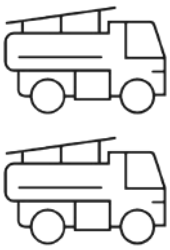	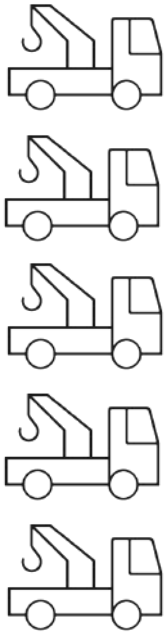	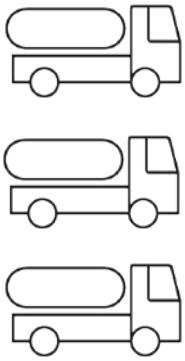
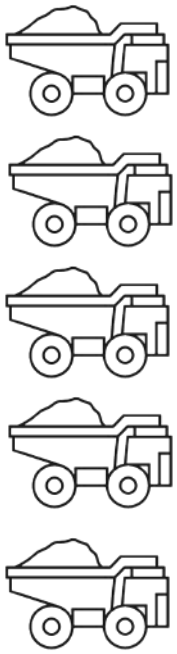	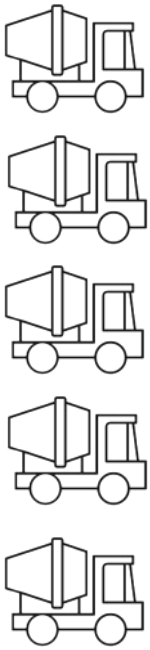	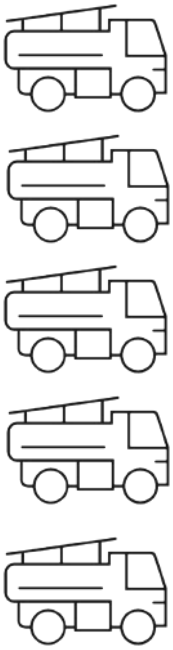	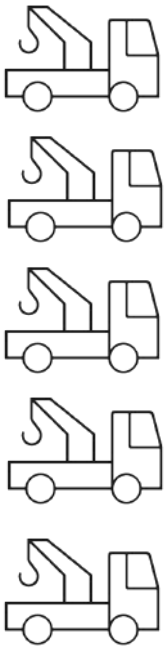	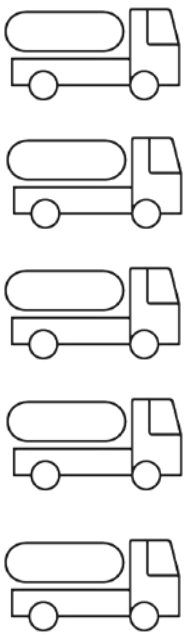
orange dump truck	blue cement truck	red fire truck	green tow truck	yellow tanker