Name: TANG MATH Time (C)

A.

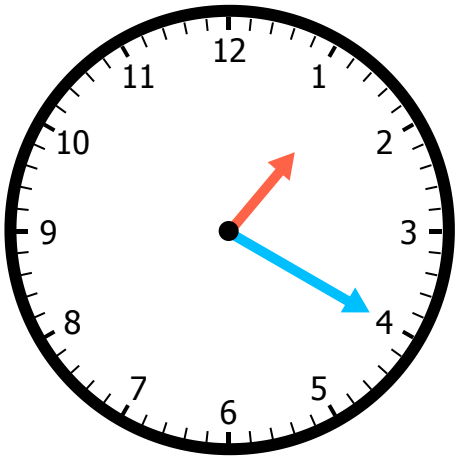

Hour hand is between: 1 & 2

Minutes after the hour: 20

What time is it? 1 :20

B.

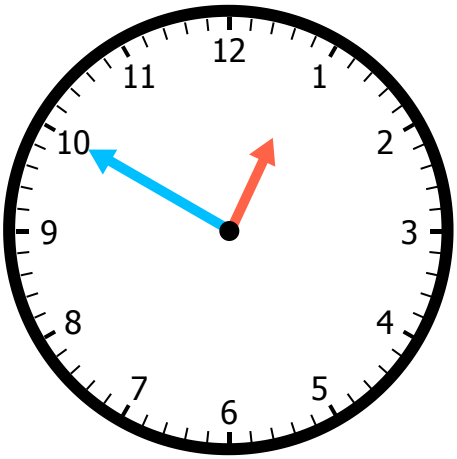

Hour hand is between: ____ & ____

Minutes after the hour: _____

What time is it? ____ : ____

C.

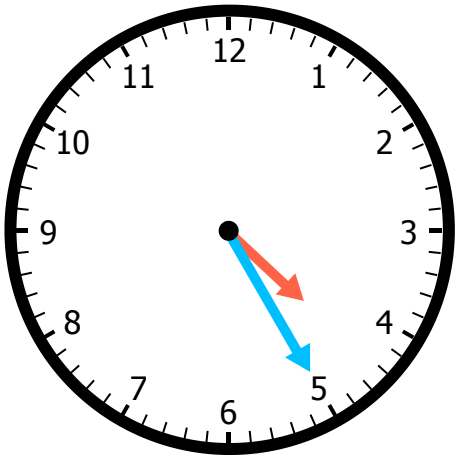

Hour hand is between: ____ & ____

Minutes after the hour: _____

What time is it? ____ : ____

D.

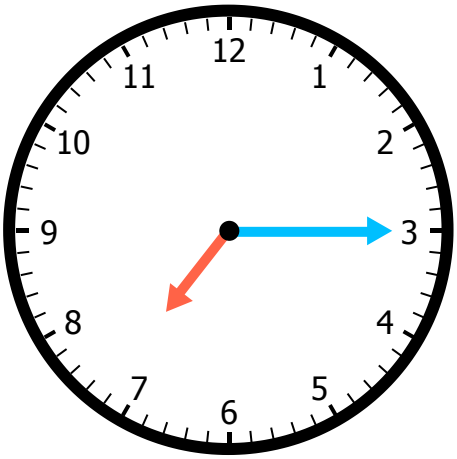

Hour hand is between: ____ & ____

Minutes after the hour: _____

What time is it? ____ : ____

TangMath.com © Tang Math LLC

Name: TANG MATH Time (P)

A.

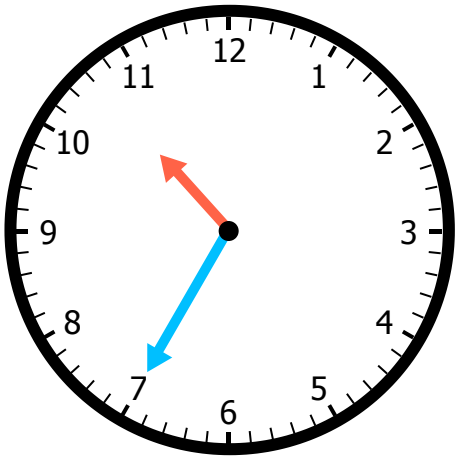

What time is it? _____ : _____

B.

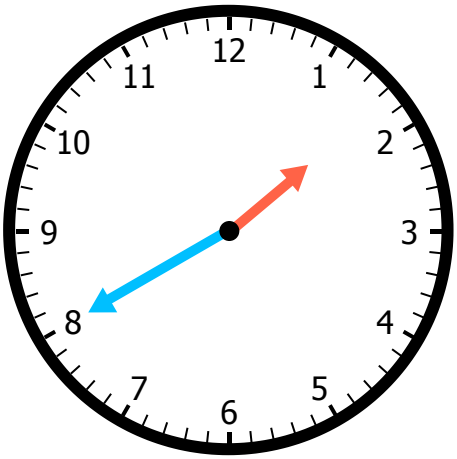

What time is it? _____ : _____

C.

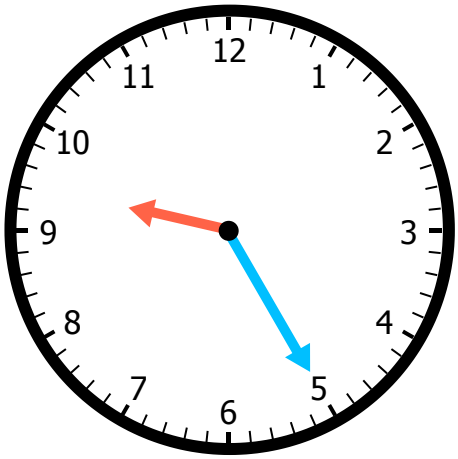

What time is it? _____ : _____

D.

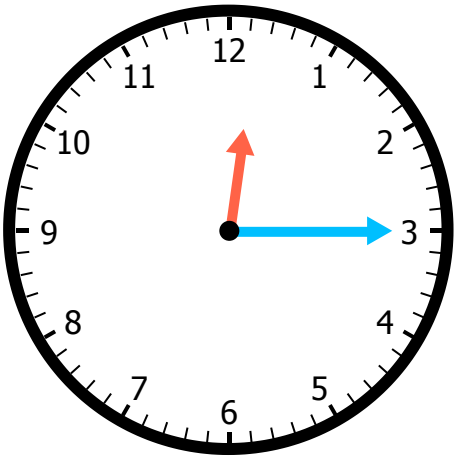

What time is it? _____ : _____

TangMath.com © Tang Math LLC

Name: Time (A)

A.

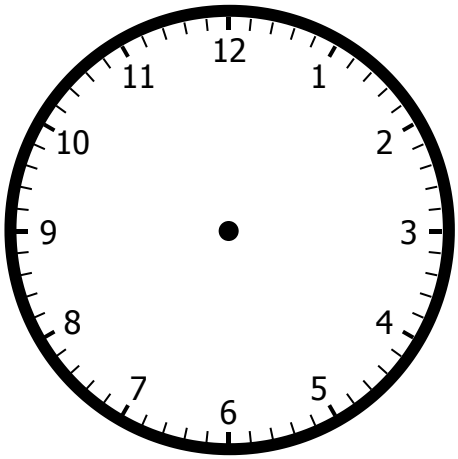

Draw hands on the clock to show 7:20.

B.

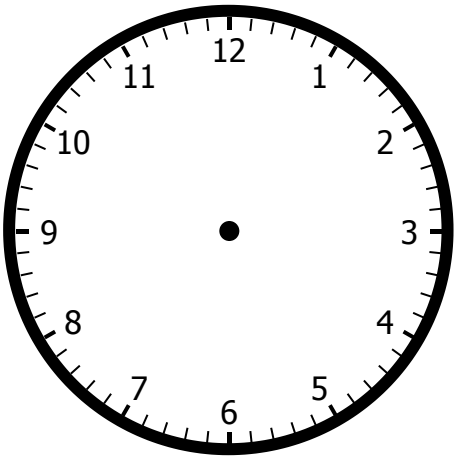

Draw hands on the clock to show 11:50.

C.

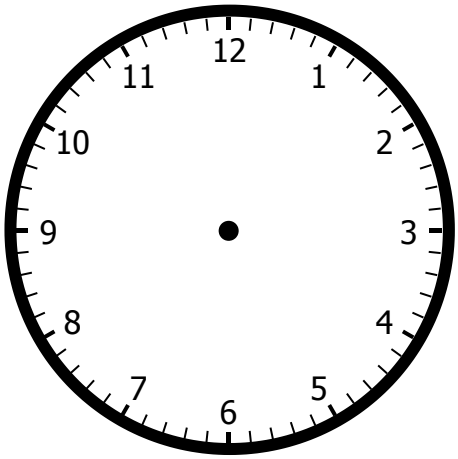

Draw hands on the clock to show 2:40.

D.

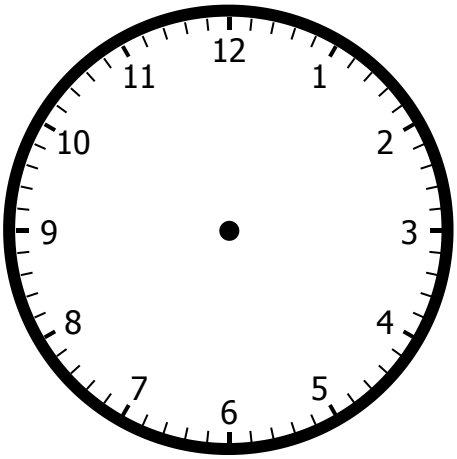

Draw hands on the clock to show 1:55.

TangMath.com © Tang Math LLC

Name:

Problem of the Day Lesson 126

Write each time in digital format. To calculate the minute hand, add 5 or 10 minutes to the number of minutes in the quarter hour or a half hour.

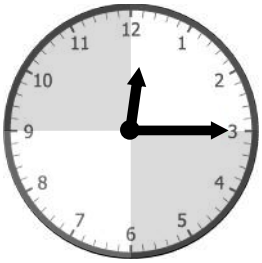

12 : 15

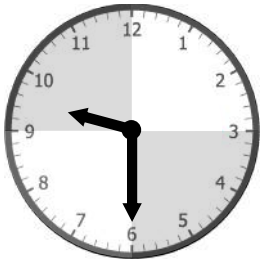

9 : 30

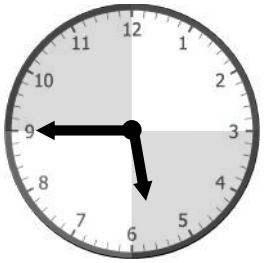

5 : 45

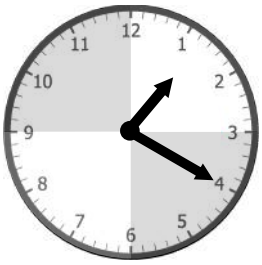

____ : ____

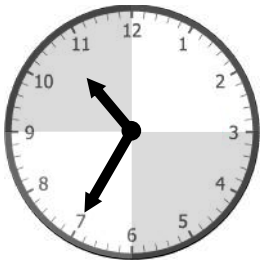

____ : ____

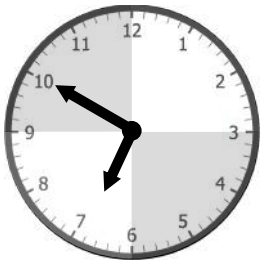

____ : ____

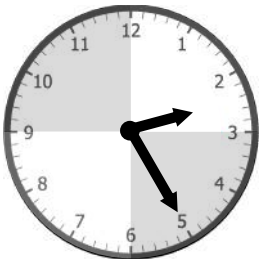

____ : ____

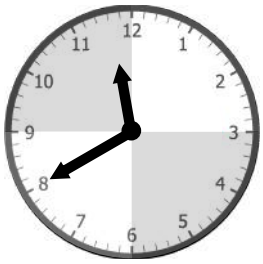

____ : ____

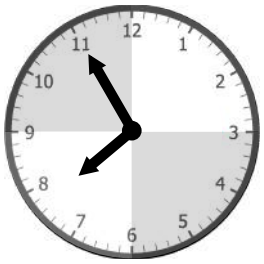

____ : ____

TangMath.com © Tang Math LLC

Name:

MATCH TIME - B

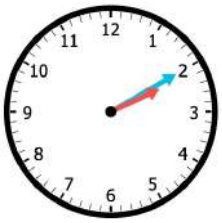

Draw lines to connect the clock on the left with the matching time on the right.

5:55

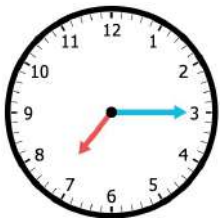

2:10

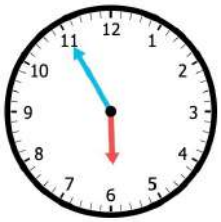

7:15

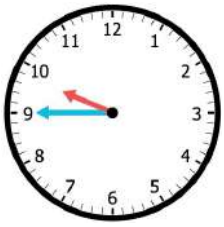

3:20

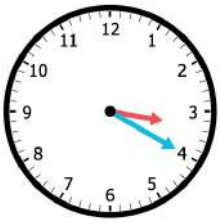

9:45